Halvt og halvt

Navn: _____ Dato: _____

Farv den ene halvdel af hver figur.

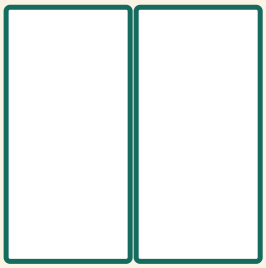

1

$\frac{1}{2}$ →

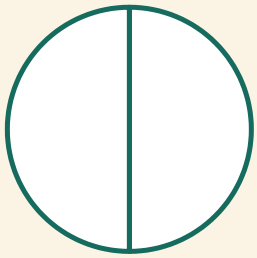

2

$\frac{1}{2}$ →

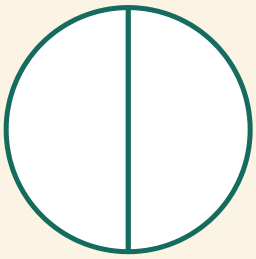

3

$\frac{1}{2}$ →

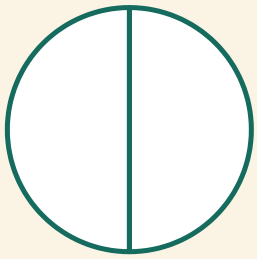

4

$\frac{1}{2}$ →