Skravér brøken

Navn: _____ Dato: _____

Farv det rigtige antal dele for at vise hver brøk.

1

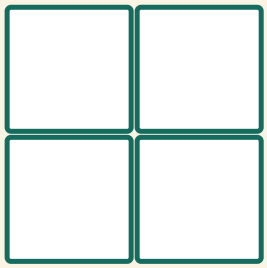

$\frac{1}{4}$ →

2

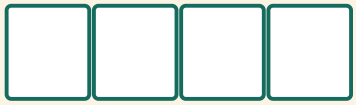

$\frac{3}{4}$ →

3

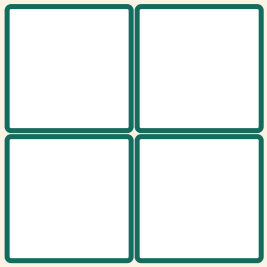

$\frac{2}{4}$ →

4

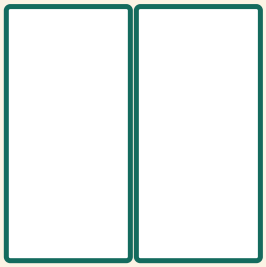

$\frac{1}{2}$ →