Skravér brøken

Navn: _____ Dato: _____

Farv det rigtige antal dele for at vise hver brøk.

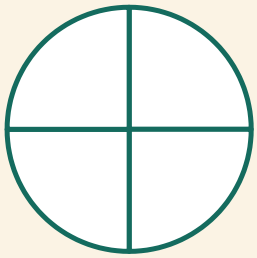

1

$\frac{2}{4}$ →

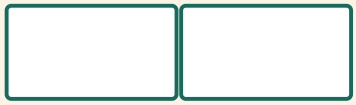

2

$\frac{1}{2}$ →

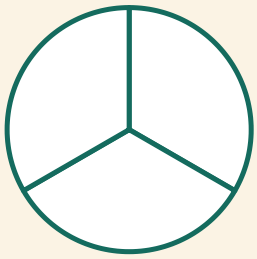

3

$\frac{1}{3}$ →

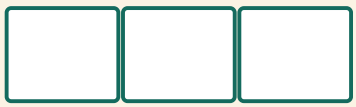

4

$\frac{2}{3}$ →