Navngiv brøken

Navn: _____ Dato: _____

Skriv brøken, de skraverede dele viser.

1

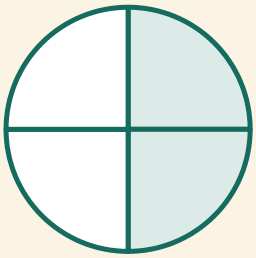

2

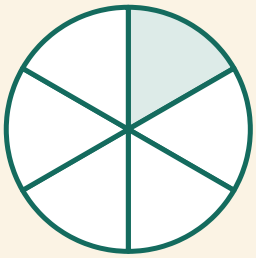

3

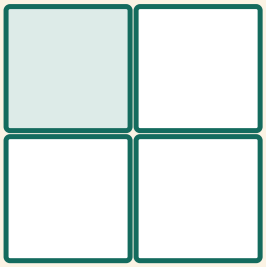

4

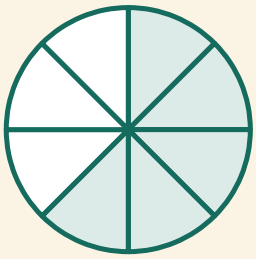