Hvor mange spejllinjer?

Navn: _____ Dato: _____

Skriv hvor mange spejllinjer hver figur har.

1

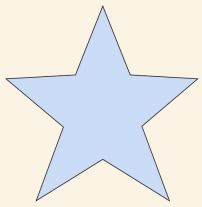

2

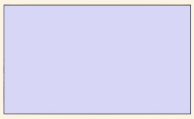

3

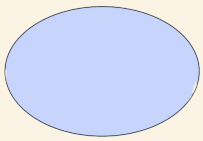

4

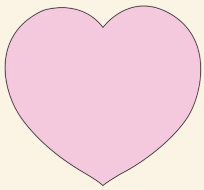

5

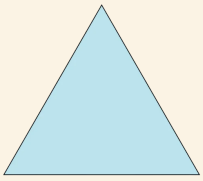

6

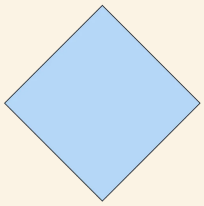