Klodstårne

Navn: _____ Dato: _____

Tæl alle klodserne i hvert tårn. Skriv det samlede antal.

1

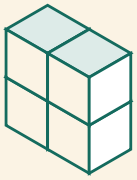

2

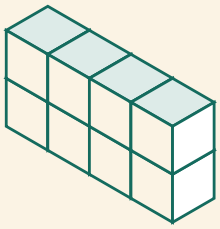

3

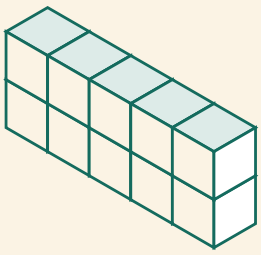

4

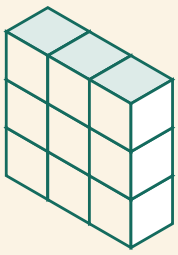