Skattejagt

Følg sporene og find skatten!

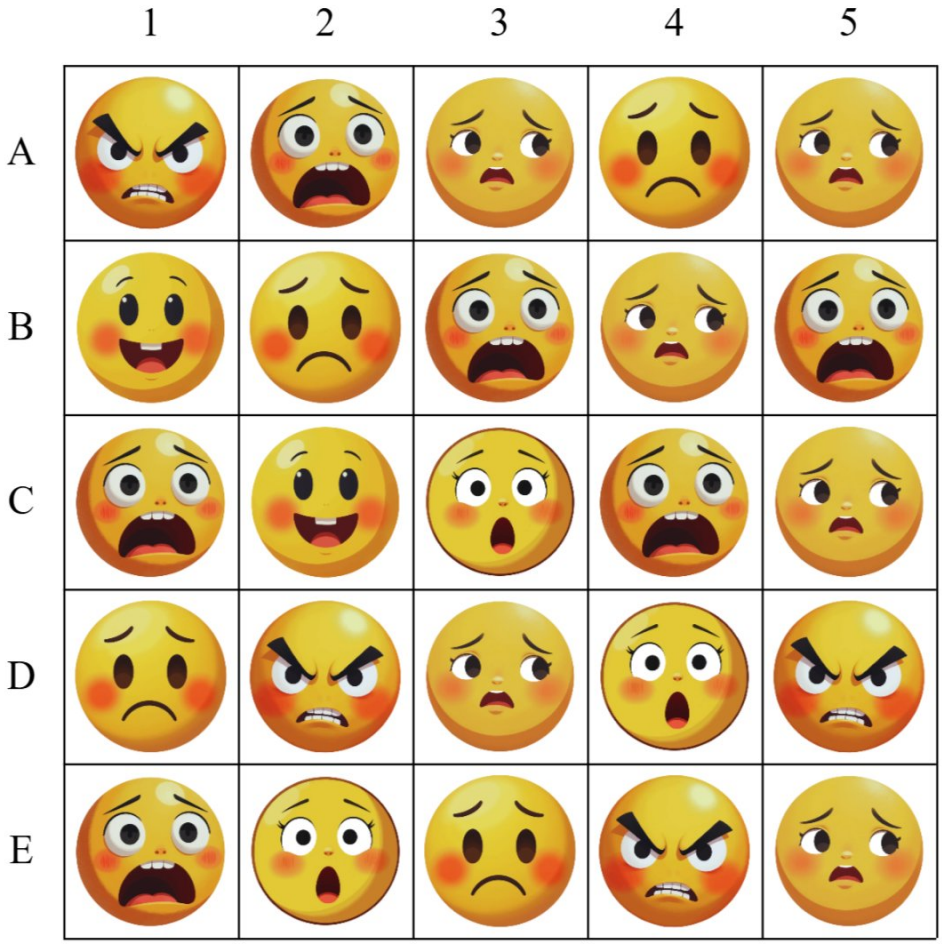

Start ved B1.
Flyt ned 3 felter.
Flyt op 1 felt.
Flyt op 1 felt.
Flyt op 1 felt Hvor er skatten?

Made with LessonCraftStudio.com