Skattejagt

Følg sporene og find skatten!

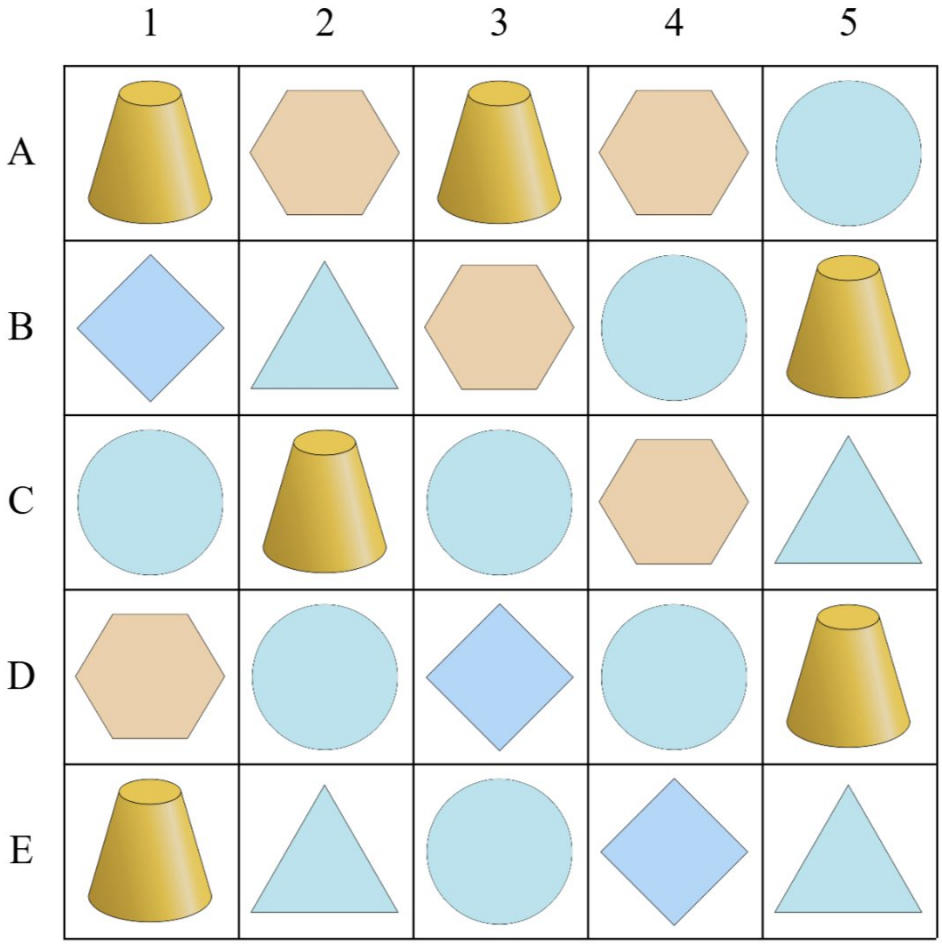

Start ved C4.
Flyt ned 1 felt.
Flyt op 3 felter.
Flyt ned 2 felter.
Flyt op 2 felter Hvor er skatten?

Made with LessonCraftStudio.com