Skattejagt

Følg sporene og find skatten!

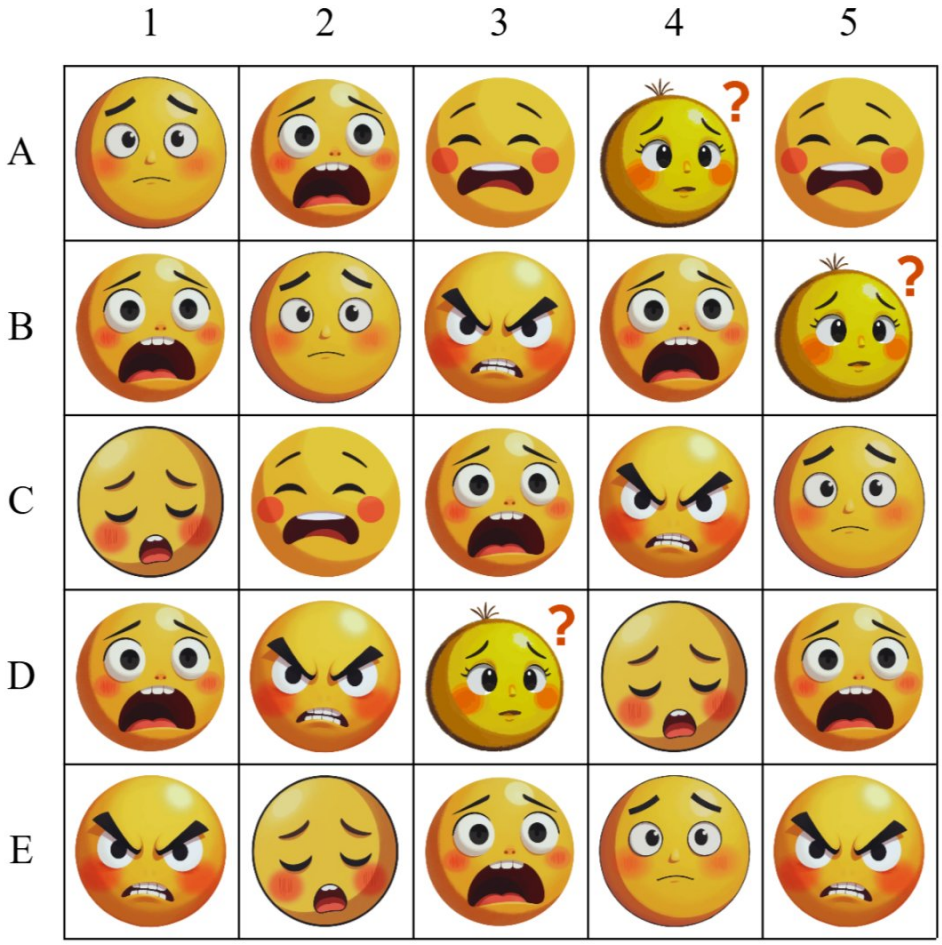

Start ved C3.
Flyt sydpå 2 felter.
Flyt nordpå 2 felter.
Flyt østpå 1 felt.
Flyt sydpå 2 felter Hvor er skatten?

Made with LessonCraftStudio.com