Skattejagt

Følg sporene og find skatten!

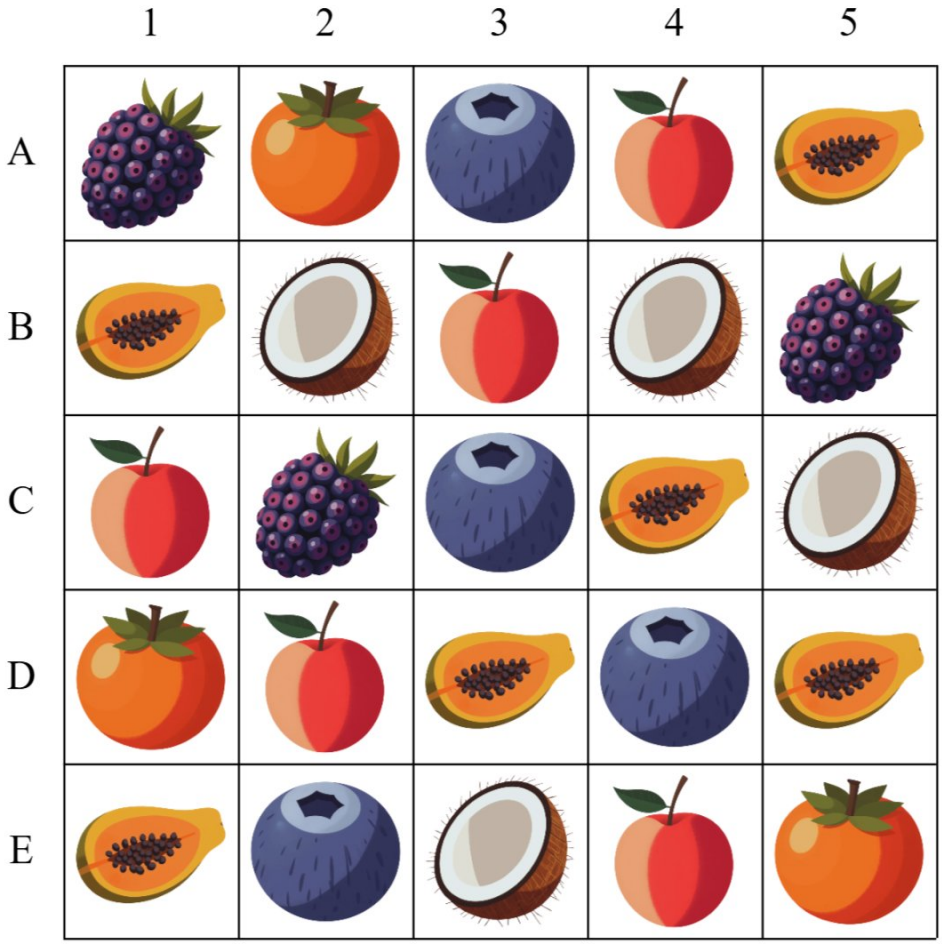

Start ved C5.
Flyt nordpå 1 felt.
Flyt nordpå 1 felt.
Flyt vestpå 2 felter.
Flyt sydpå 1 felt Hvor er skatten?

Made with LessonCraftStudio.com