Skattejagt

Følg sporene og find skatten!

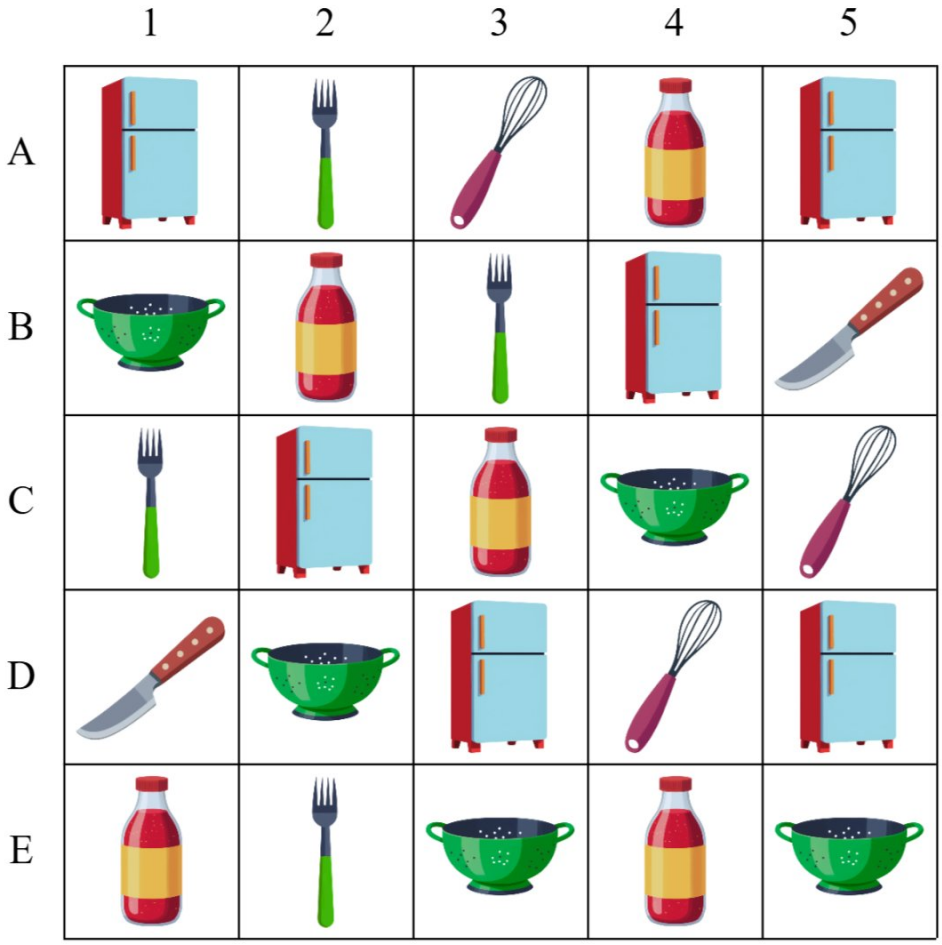

Start ved E2.
Flyt nordpå 2 felter.
Flyt nordpå 1 felt.
Flyt østpå 1 felt.
Flyt østpå 1 felt Hvor er skatten?

Made with LessonCraftStudio.com