Wie heißt der Bruch?

Name: _____ Datum: _____

Schreibe den Bruch auf, den die angemalten Teile zeigen.

1

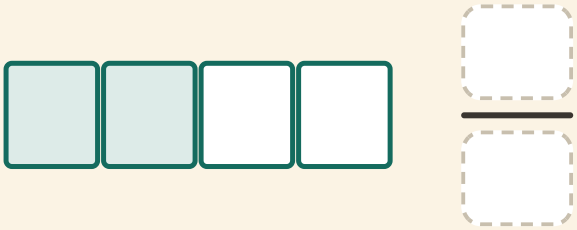

2

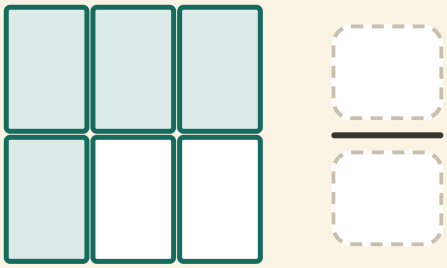

3

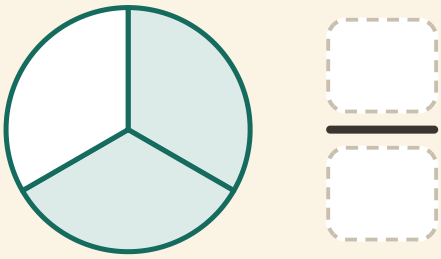

4

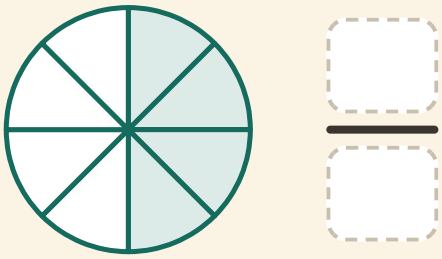