Brüche anmalen

Name: _____ Datum: _____

Male die richtige Anzahl Teile an, um jeden Bruch zu zeigen.

1

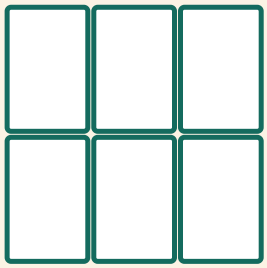

$\frac{1}{6}$ →

2

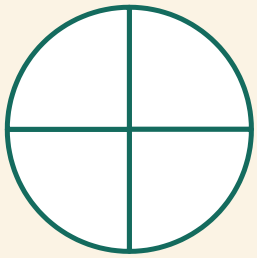

$\frac{3}{4}$ →

3

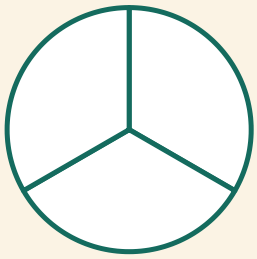

$\frac{1}{3}$ →

4

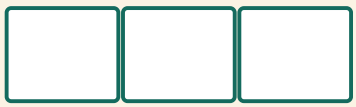

$\frac{2}{3}$ →