Halb und halb

Name: _____ Datum: _____

Male eine Hälfte jeder Form an.

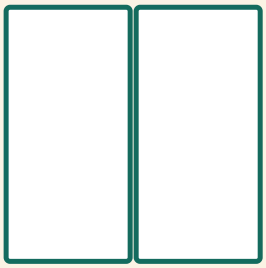

1

$\frac{1}{2}$ →

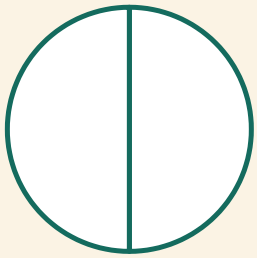

2

$\frac{1}{2}$ →

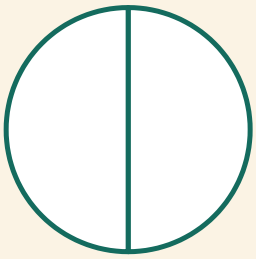

3

$\frac{1}{2}$ →

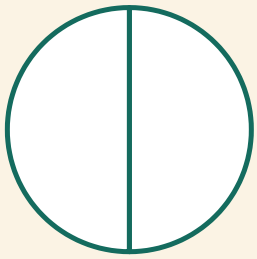

4

$\frac{1}{2}$ →