Der fehlende Faktor

Name: _____ Datum: _____

Schau dir das Punktefeld an. Schreibe den fehlenden Faktor auf.

1

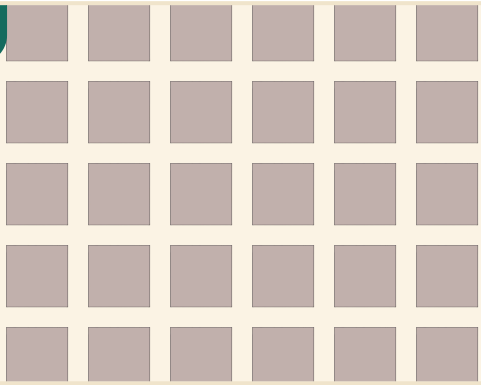

☐ × 6 = 30

2

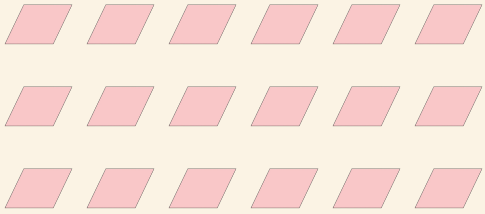

☐ × 6 = 18

3

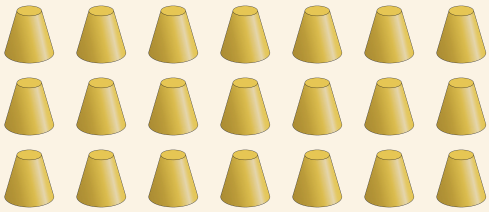

☐ × 7 = 21

4

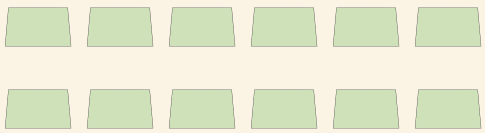

☐ × 6 = 12