Knifflige Gruppen

Name: _____ Datum: _____

Zähle die gleichen Gruppen. Vervollständige die Malaufgabe.

1

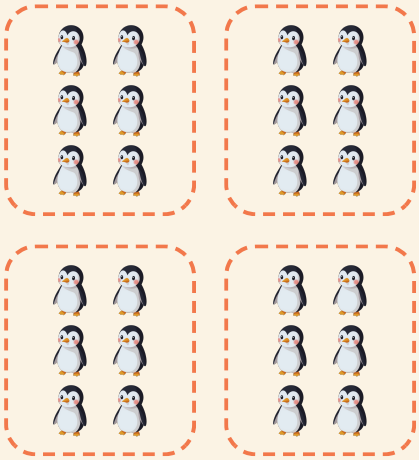

4 × 6 = ☐

2

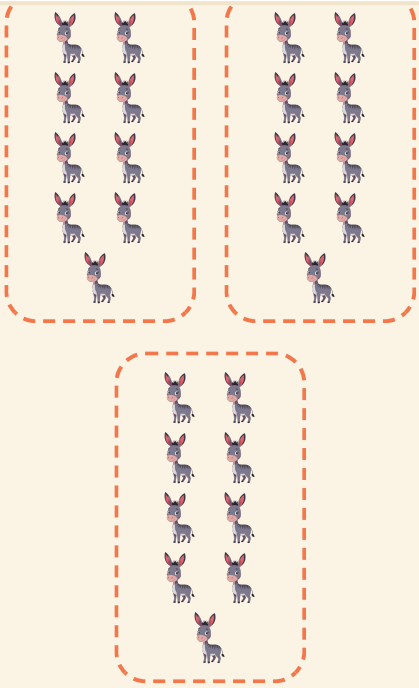

3 × 9 = ☐

3

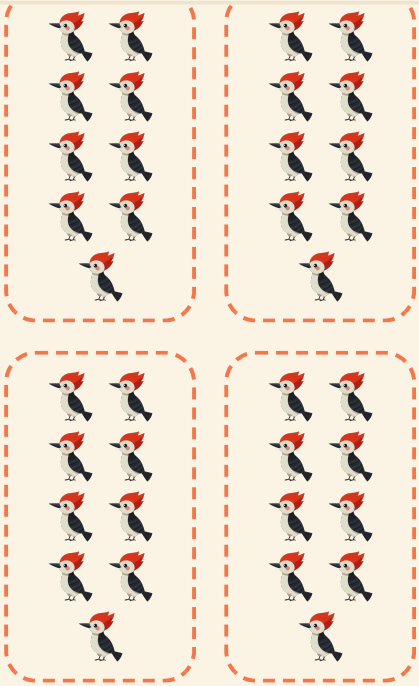

4 × 9 = ☐

4

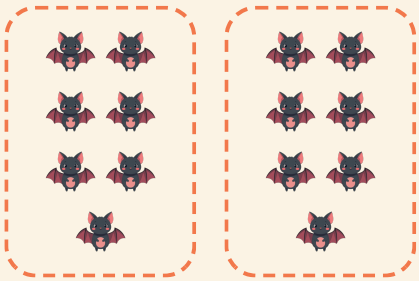

2 × 7 = ☐