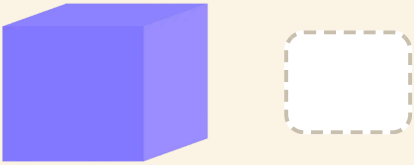


Kanten zählen

Name: _____ Datum: _____

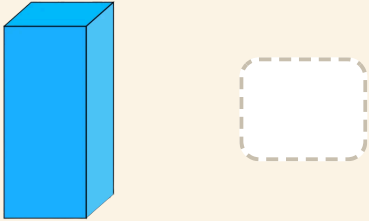
★ Schreibe auf, wie viele Kanten jeder Körper hat.

1



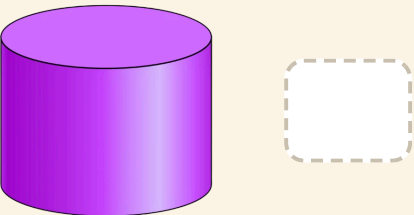
A purple cube is shown on the left. To its right is a dashed rectangular box intended for the student to write the number of edges of the cube.

2



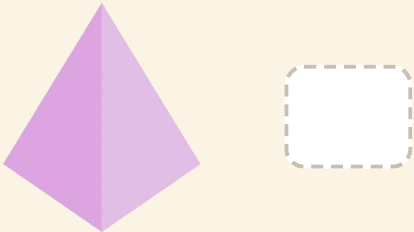
A blue rectangular prism is shown on the left. To its right is a dashed rectangular box intended for the student to write the number of edges of the prism.

3



A purple cylinder is shown on the left. To its right is a dashed rectangular box intended for the student to write the number of edges of the cylinder.

4



A purple pyramid is shown on the left. To its right is a dashed rectangular box intended for the student to write the number of edges of the pyramid.