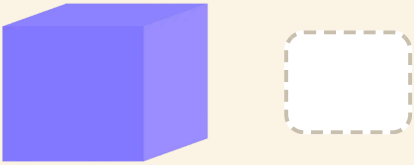


# Ecken zählen

Name: \_\_\_\_\_ Datum: \_\_\_\_\_

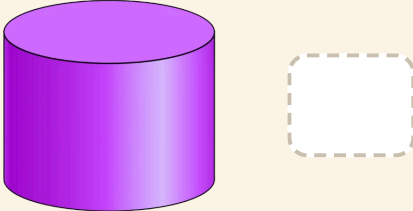
★ Schreibe auf, wie viele Ecken jeder Körper hat.

1



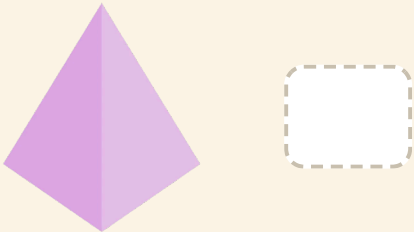
A blue 3D cube is shown on the left. To its right is a dashed rectangular box intended for the student to write the number of vertices of the cube.

2



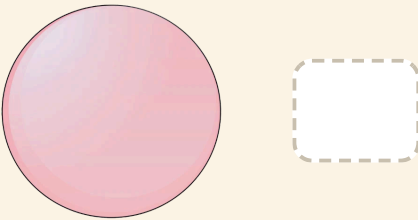
A purple 3D cylinder is shown on the left. To its right is a dashed rectangular box intended for the student to write the number of vertices of the cylinder.

3



A purple 3D pyramid is shown on the left. To its right is a dashed rectangular box intended for the student to write the number of vertices of the pyramid.

4



A red 3D sphere is shown on the left. To its right is a dashed rectangular box intended for the student to write the number of vertices of the sphere.