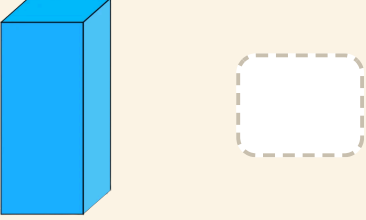


Flächen zählen

Name: _____ Datum: _____

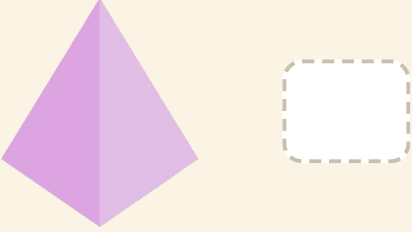
★ Schreibe auf, wie viele ebene Flächen jeder Körper hat.

1




A blue rectangular prism is shown on the left. To its right is a dashed square box for writing the number of faces.

2



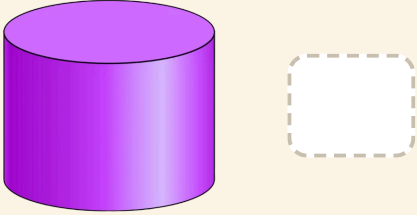
A purple pyramid is shown on the left. To its right is a dashed square box for writing the number of faces.

3



A blue cube is shown on the left. To its right is a dashed square box for writing the number of faces.

4



A purple cylinder is shown on the left. To its right is a dashed square box for writing the number of faces.