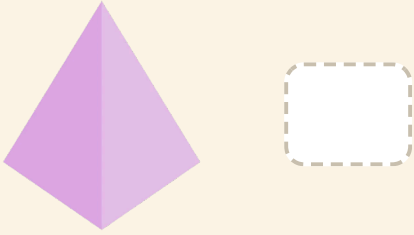


Kanten zählen

Name: _____ Datum: _____

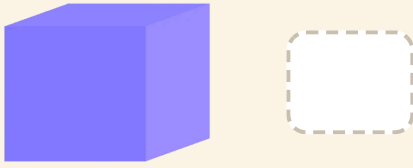
★ Schreibe auf, wie viele Kanten jeder Körper hat.

1



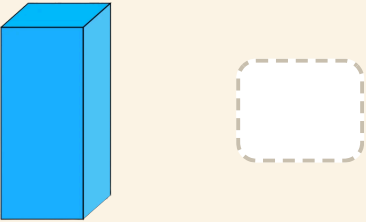
A purple pyramid is shown on the left. To its right is a dashed rectangular box for writing the number of edges.

2



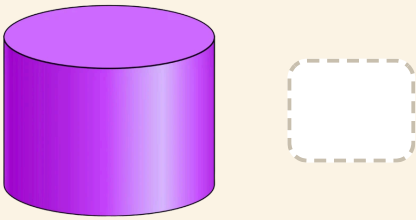
A blue cube is shown on the left. To its right is a dashed rectangular box for writing the number of edges.

3



A blue rectangular prism is shown on the left. To its right is a dashed rectangular box for writing the number of edges.

4



A purple cylinder is shown on the left. To its right is a dashed rectangular box for writing the number of edges.