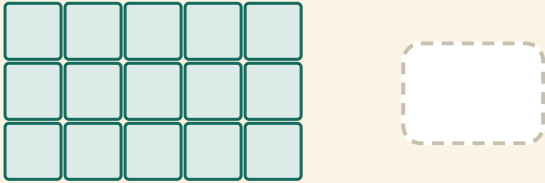


Rundherum gemessen

Name: _____ Datum: _____


★ Zähle die Kästchenkanten rund um jedes Rechteck. Schreibe den Umfang auf.

1




A 3x5 grid of light blue squares is shown on the left. To its right is a dashed rounded rectangle with a width of 5 units and a height of 3 units, matching the grid's dimensions.

2



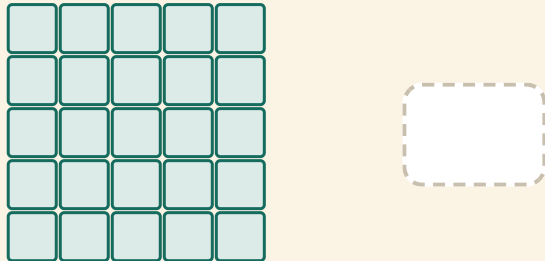
A 4x3 grid of light blue squares is shown on the left. To its right is a dashed rounded rectangle with a width of 3 units and a height of 4 units, matching the grid's dimensions.

3



A 3x3 grid of light blue squares is shown on the left. To its right is a dashed rounded rectangle with a width of 3 units and a height of 3 units, matching the grid's dimensions.

4



A 5x5 grid of light blue squares is shown on the left. To its right is a dashed rounded rectangle with a width of 5 units and a height of 5 units, matching the grid's dimensions.