# Seiten zählen

Name: _____ Datum: _____

Zähle die Seiten jeder Form. Schreibe die Zahl auf.

1

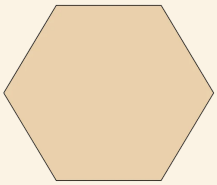

2

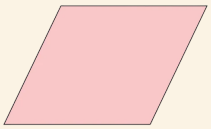

3

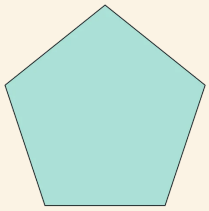

4

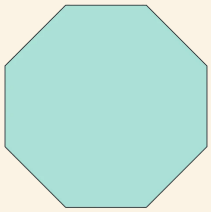

5

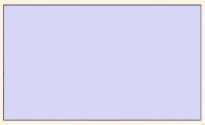

6

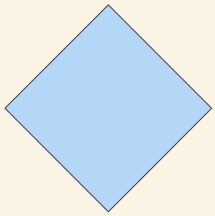