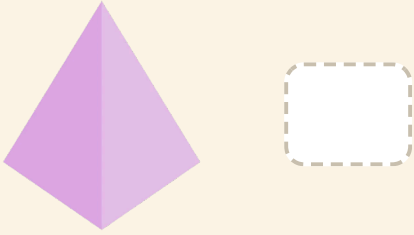


# Flächen zählen

Name: \_\_\_\_\_ Datum: \_\_\_\_\_

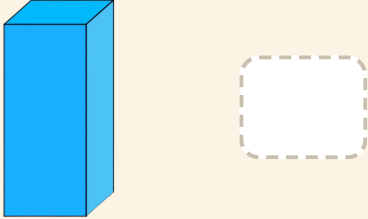
★ Schreibe auf, wie viele ebene Flächen jeder Körper hat.

1



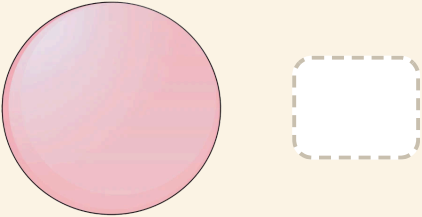
A purple pyramid is shown on the left. To its right is a dashed rectangular box intended for the student to write the number of flat faces the pyramid has.

2




A blue rectangular prism is shown on the left. To its right is a dashed rectangular box intended for the student to write the number of flat faces the prism has.

3



A red sphere is shown on the left. To its right is a dashed rectangular box intended for the student to write the number of flat faces the sphere has.

4



A purple cube is shown on the left. To its right is a dashed rectangular box intended for the student to write the number of flat faces the cube has.