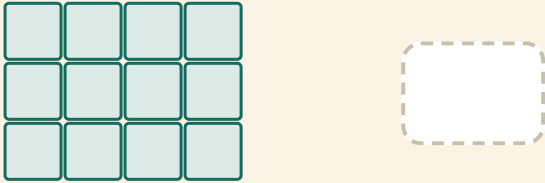


# Rundherum gemessen

Name: \_\_\_\_\_ Datum: \_\_\_\_\_


★ Zähle die Kästchenkanten rund um jedes Rechteck. Schreibe den Umfang auf.

1



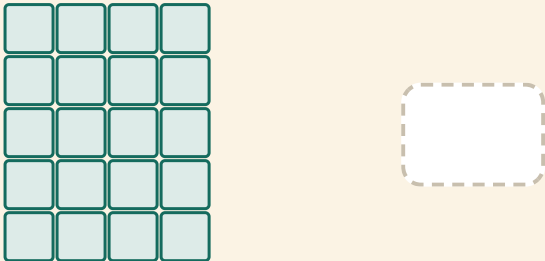
A 3x4 grid of light blue squares is shown on the left. To its right is a dashed rounded rectangle with a width of 4 units and a height of 3 units.

2



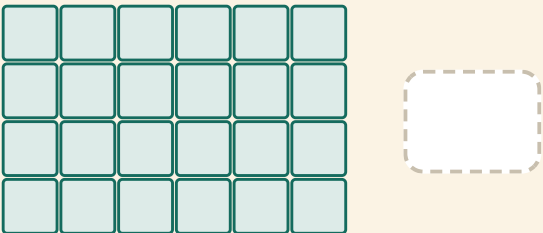
A 2x6 grid of light blue squares is shown on the left. To its right is a dashed rounded rectangle with a width of 6 units and a height of 2 units.

3



A 5x4 grid of light blue squares is shown on the left. To its right is a dashed rounded rectangle with a width of 4 units and a height of 5 units.

4



A 4x6 grid of light blue squares is shown on the left. To its right is a dashed rounded rectangle with a width of 6 units and a height of 4 units.