Wie viele Spiegelachsen?

Name: _____ Datum: _____

Schreibe auf, wie viele Spiegelachsen jede Form hat.

1

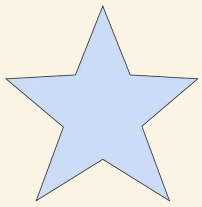

2

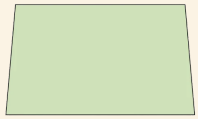

3

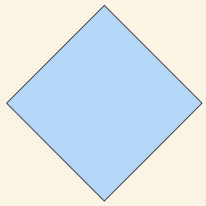

4

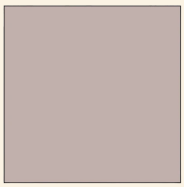

5

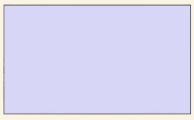

6

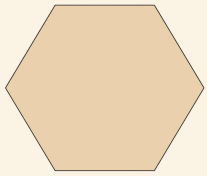