Würfeltürme

Name: _____ Datum: _____

Zähle alle Würfel in jedem Turm. Schreibe die Anzahl auf.

1

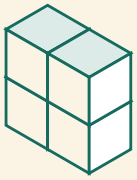

2

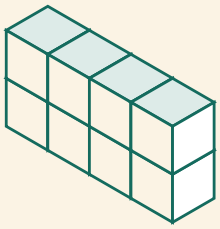

3

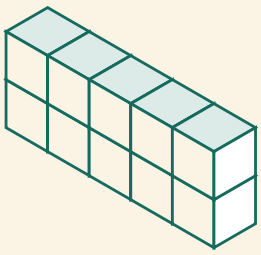

4

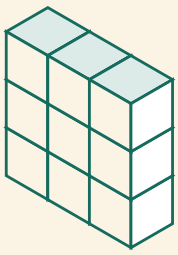