

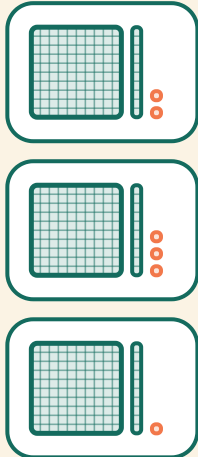
# Passende Blöcke

Name: \_\_\_\_\_ Datum: \_\_\_\_\_

★ Kreise die Blöcke ein, die die Zahl zeigen.

1

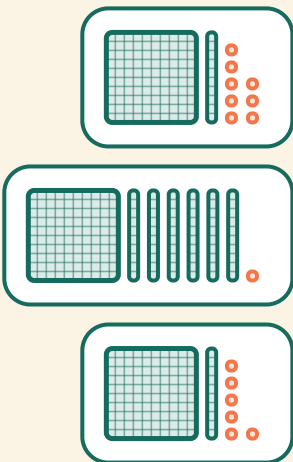
111



Three base ten blocks are shown, separated by a vertical dashed line. Each block consists of a 10x10 grid and a vertical bar on the right. The top block has one full grid and one dot. The middle block has one full grid and ten dots. The bottom block has one full grid and one dot.

2

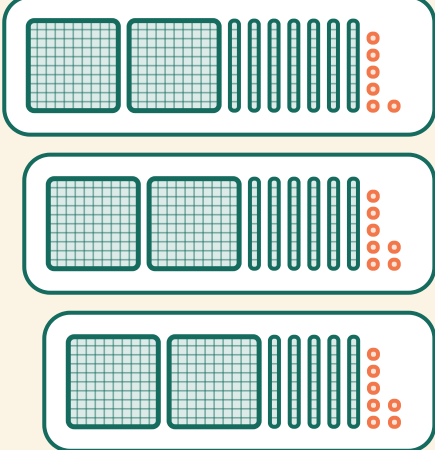
116



Three base ten blocks are shown, separated by a vertical dashed line. The top block has one full grid and six dots. The middle block has one full grid and six vertical bars. The bottom block has one full grid and six dots.

3

267



Three base ten blocks are shown, separated by a vertical dashed line. The top block has two full grids and seven dots. The middle block has two full grids and seven vertical bars. The bottom block has two full grids and seven dots.