Addition Fun

Find the missing number to make the addition correct!

1. 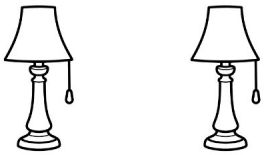 + ___ = 6

2. 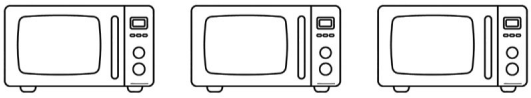 + ___ = 4

3. 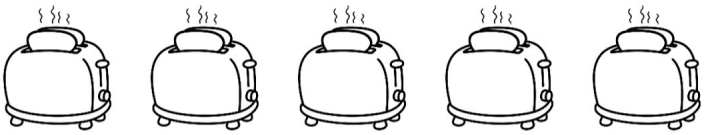 + ___ = 9

4. 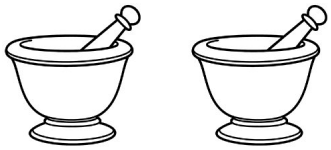 + ___ = 6

5. 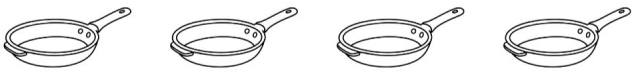 + ___ = 6

6. 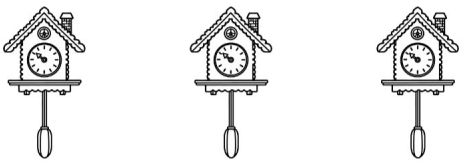 + ___ = 7

Made with LessonCraftStudio.com