Addition Fun

Add the numbers and write your answers!

1. 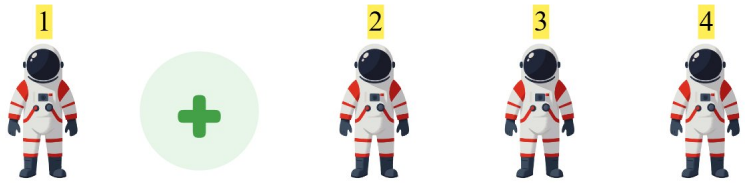

1 + 3 = 4

2. 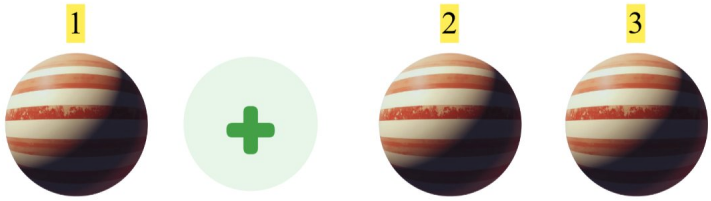

1 + 2 = 3

3. 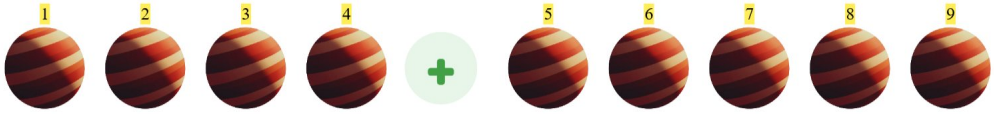

4 + 5 = 9

4. 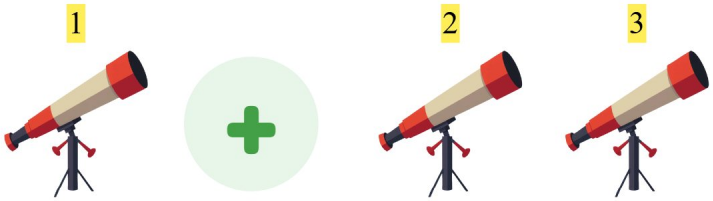

1 + 2 = 3

5. 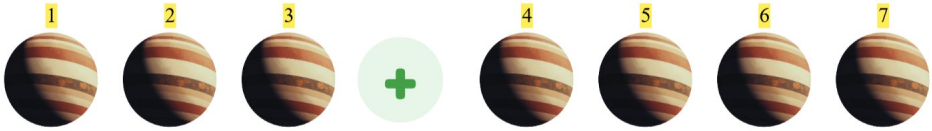

3 + 4 = 7

6. 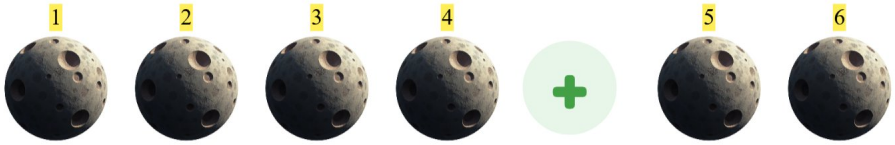

4 + 2 = 6

Made with LessonCraftStudio.com