Addition Fun

Count the images, add the number, and write your answer!

1. 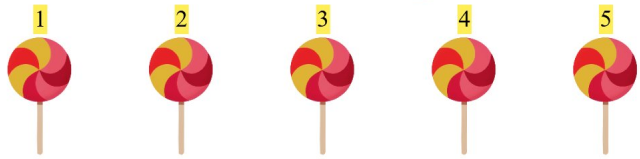

+ 1 = 5 + 1 = 6

2. 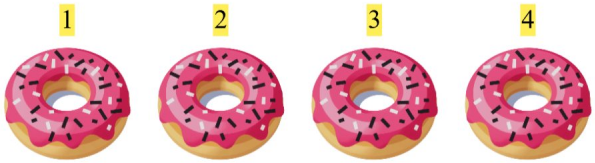

+ 4 = 4 + 4 = 8

3. 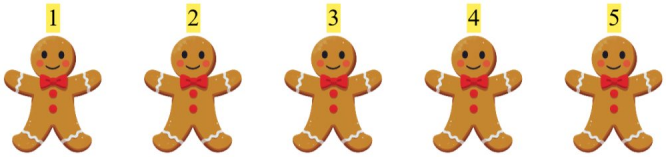

+ 1 = 5 + 1 = 6

4. 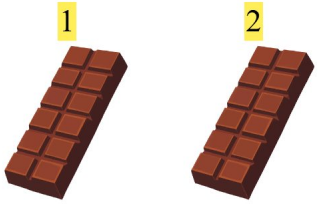

+ 2 = 2 + 2 = 4

5. 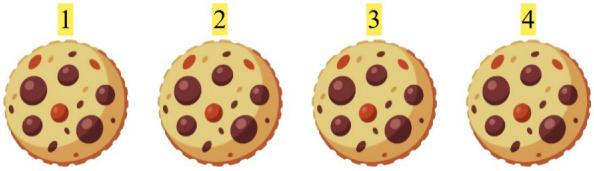

+ 4 = 4 + 4 = 8

6. 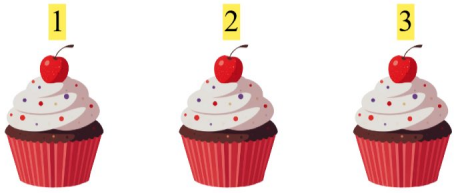

+ 4 = 3 + 4 = 7

Made with LessonCraftStudio.com