Addition Fun

Count the images, add the number, and write your answer!

1. 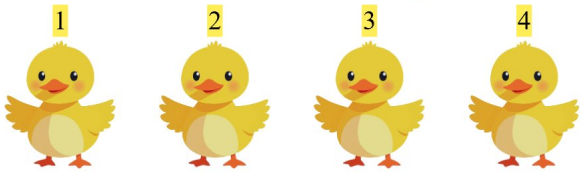

+ 2 4 + 2 = 6

2. 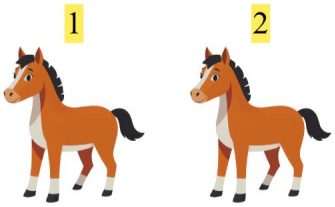

+ 1 2 + 1 = 3

3. 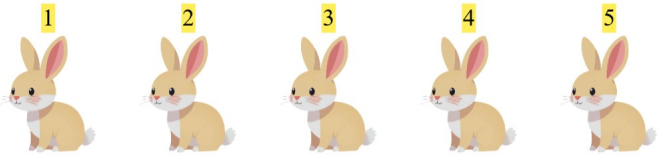

+ 1 5 + 1 = 6

4. 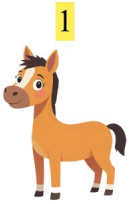

+ 1 1 + 1 = 2

5. 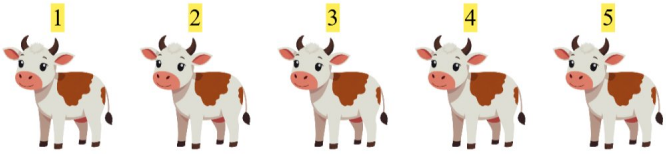

+ 2 5 + 2 = 7

6. 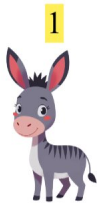

+ 5 1 + 5 = 6

Made with LessonCraftStudio.com