Addition Fun

Count the images, add the number, and write your answer!

1. 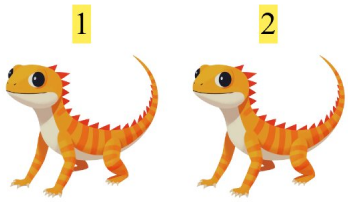

+ 4 2 + 4 = 6

2. 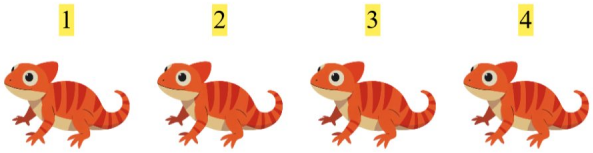

+ 2 4 + 2 = 6

3. 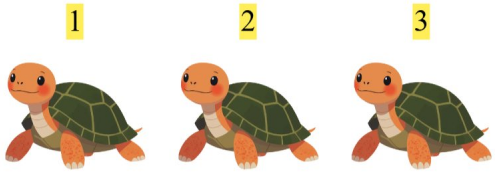

+ 3 3 + 3 = 6

4. 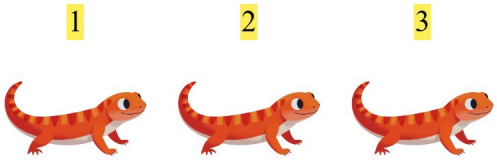

+ 3 3 + 3 = 6

5. 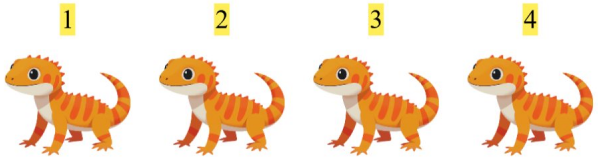

+ 4 4 + 4 = 8

6. 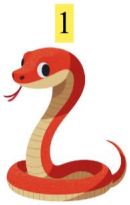

+ 1 1 + 1 = 2

Made with LessonCraftStudio.com