Addition Fun

Count the images, add the number, and write your answer!

1. 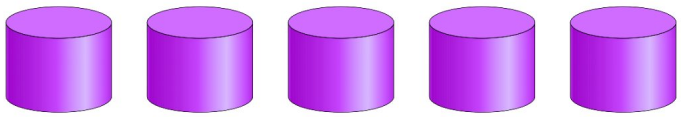 + 1 = ___

2. 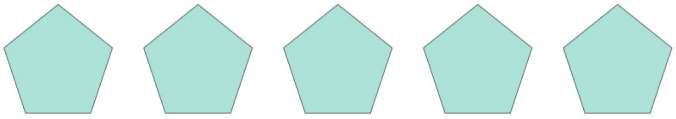 + 1 = ___

3. 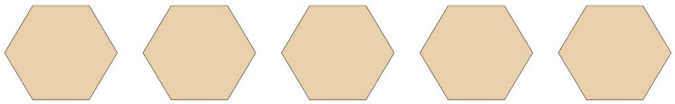 + 4 = ___

4. 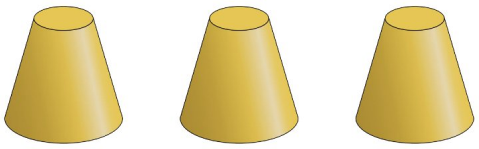 + 3 = ___

5. 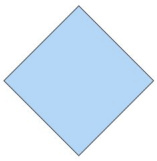 + 3 = ___

6. 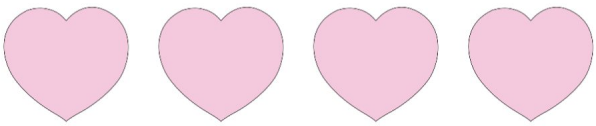 + 2 = ___

Made with LessonCraftStudio.com