Addition Fun

Count the images, add the number, and write your answer!

1. 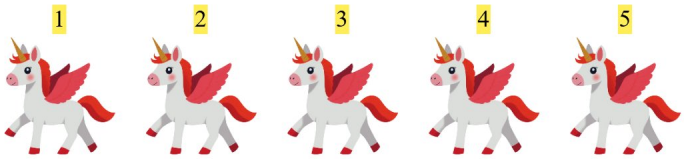

+ 1 = 5 + 1 = 6

2. 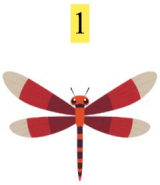

+ 3 = 1 + 3 = 4

3. 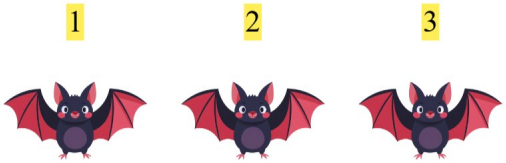

+ 1 = 3 + 1 = 4

4. 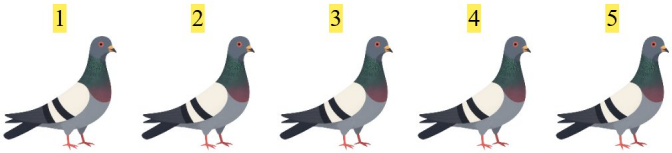

+ 4 = 5 + 4 = 9

5. 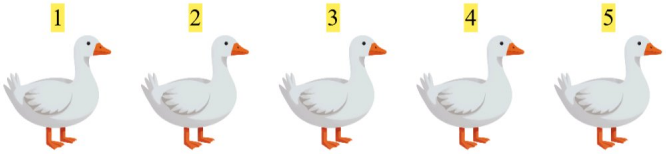

+ 3 = 5 + 3 = 8

6. 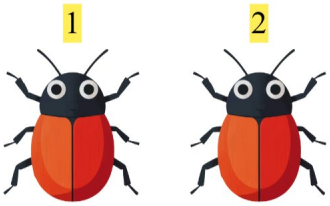

+ 1 = 2 + 1 = 3

Made with LessonCraftStudio.com