Share It Fairly

Name: _____ Date: _____

Share the pile equally into the bins. Write how many each gets.

1

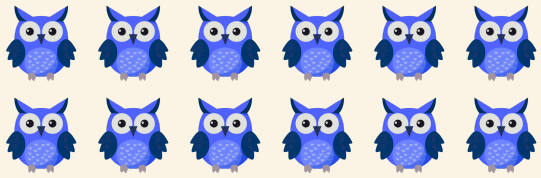

12 ÷ 3 = ☐

2

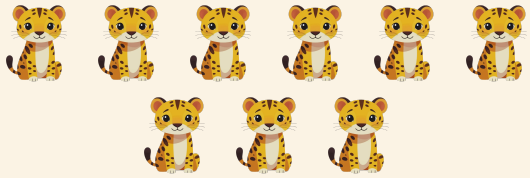

9 ÷ 3 = ☐

3

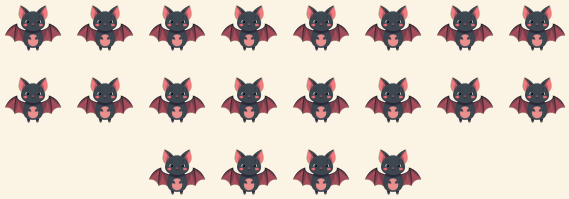

20 ÷ 4 = ☐

4

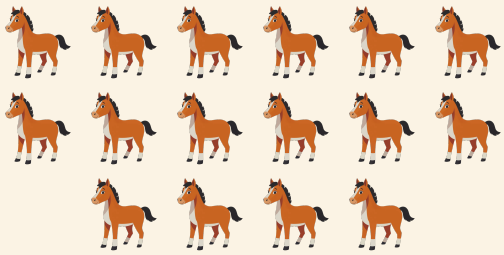

16 ÷ 4 = ☐