# Easy Groups

Name: _____ Date: _____

Count the equal groups. Finish the multiplication.

**1**

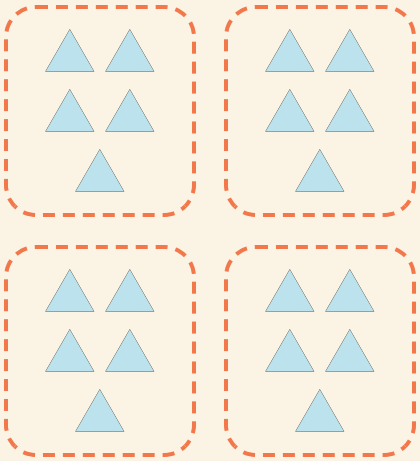

$4 \times 5 =$ ☐

**2**

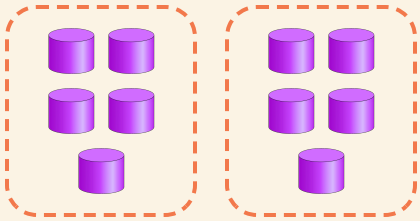

$2 \times 5 =$ ☐

**3**

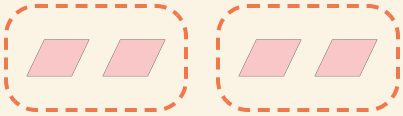

$2 \times 2 =$ ☐

**4**

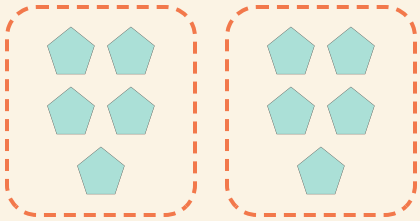

$2 \times 5 =$ ☐