Times Families

Name: _____ Date: _____

Use the array to finish all four number sentences.

1

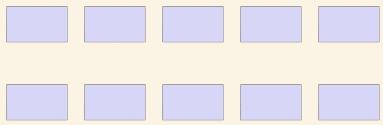

$2 \times 5 =$ ☐

$5 \times 2 =$ ☐

$10 \div 2 =$ ☐

$10 \div 5 =$ ☐

2

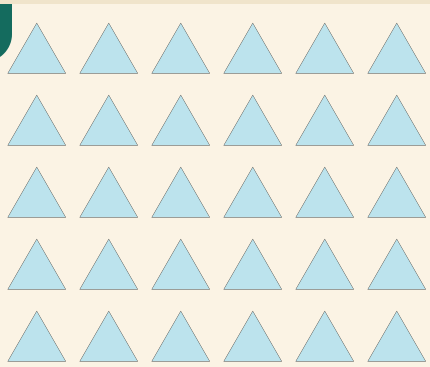

$5 \times 6 =$ ☐

$6 \times 5 =$ ☐

$30 \div 5 =$ ☐

$30 \div 6 =$ ☐

3

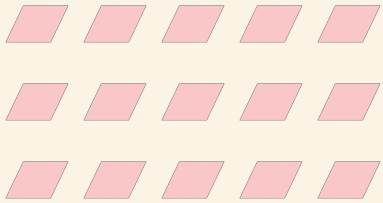

$3 \times 5 =$ ☐

$5 \times 3 =$ ☐

$15 \div 3 =$ ☐

$15 \div 5 =$ ☐

4

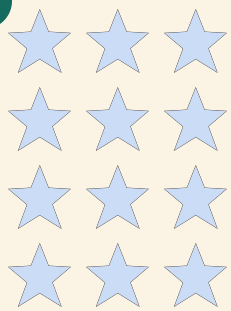

$4 \times 3 =$ ☐

$3 \times 4 =$ ☐

$12 \div 4 =$ ☐

$12 \div 3 =$ ☐