# Count the Array

Name: _____ Date: _____

Count the rows of pictures. Write how many in all.

**1**

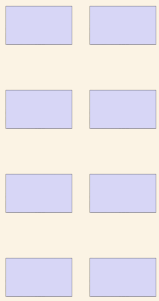

**2**

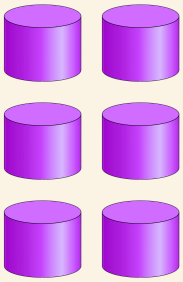

**3**

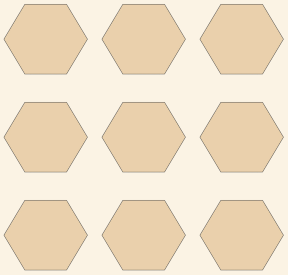

**4**

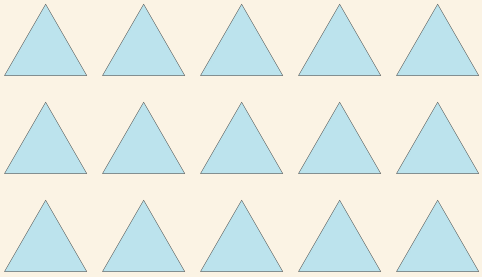