


Big Arrays

Name: _____ Date: _____


★ Count the rows of pictures. Write how many in all.

1




A 3x3 grid of playing cards, specifically Aces of Diamonds. To the right of the grid is a dashed rectangular box for writing the total count.

2




A 3x4 grid of girl figures wearing red dresses and hats. To the right of the grid is a dashed rectangular box for writing the total count.

3



A 2x4 grid of girl figures wearing blue overalls and having pigtails. To the right of the grid is a dashed rectangular box for writing the total count.

4



A 2x6 grid of red bicycles. To the right of the grid is a dashed rectangular box for writing the total count.