# Times Families

Name: _____ Date: _____

Use the array to finish all four number sentences.

**1**

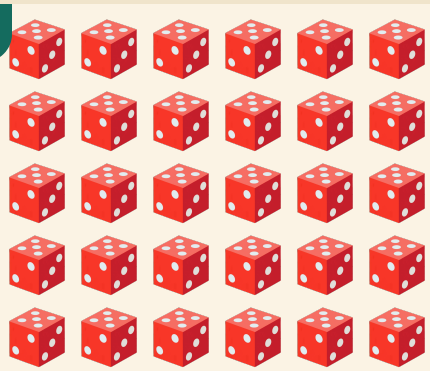

$5 \times 6 =$ ☐

$6 \times 5 =$ ☐

$30 \div 5 =$ ☐

$30 \div 6 =$ ☐

**2**

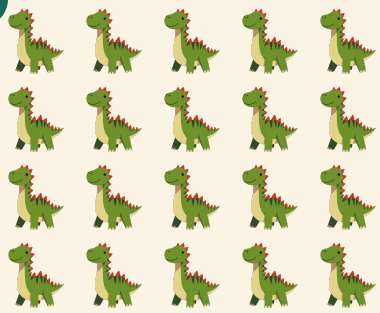

$4 \times 5 =$ ☐

$5 \times 4 =$ ☐

$20 \div 4 =$ ☐

$20 \div 5 =$ ☐

**3**

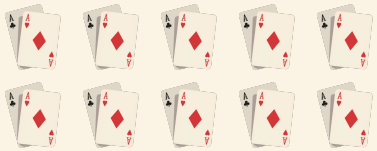

$2 \times 5 =$ ☐

$5 \times 2 =$ ☐

$10 \div 2 =$ ☐

$10 \div 5 =$ ☐

**4**

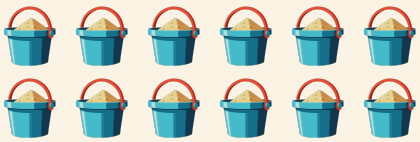

$2 \times 6 =$ ☐

$6 \times 2 =$ ☐

$12 \div 2 =$ ☐

$12 \div 6 =$ ☐