Read the Blocks

Name: _____ Date: _____

Count the hundreds, tens, and ones. Write the number they show.

1

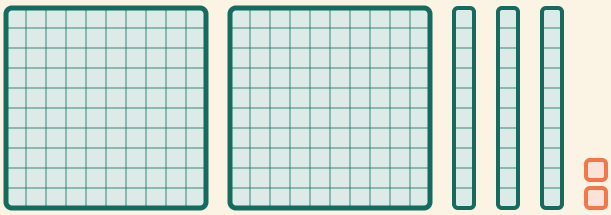

2

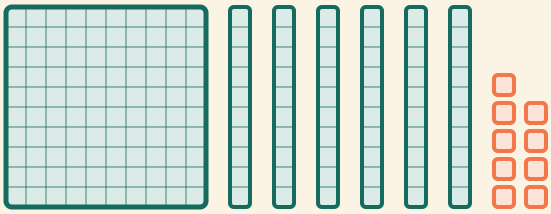

3

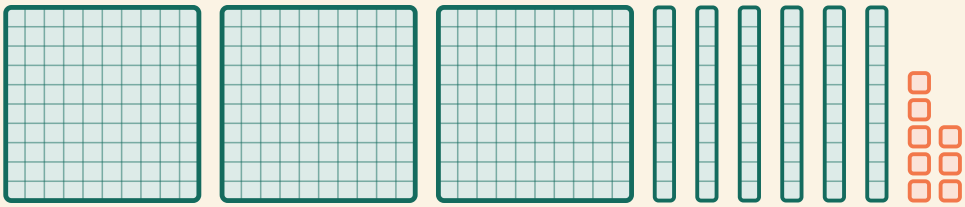

4

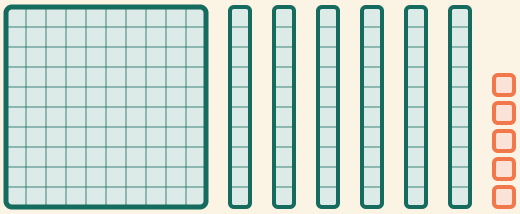