Which Has Fewer?

Name: _____ Date: _____

Look at both groups. Circle the group that has FEWER.

1

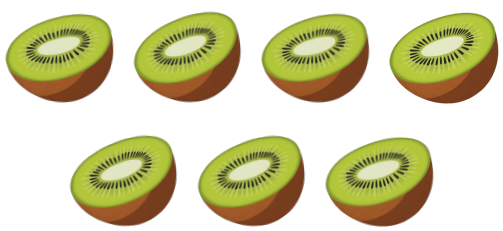

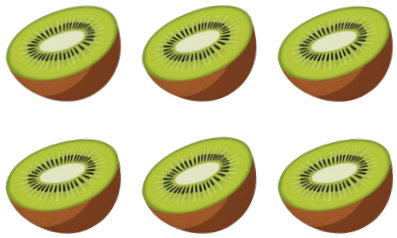

2

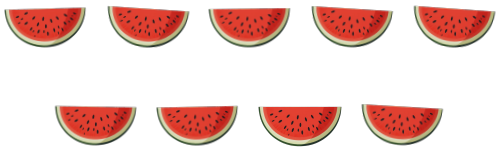

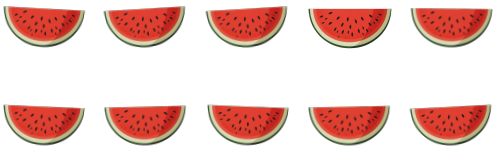

3

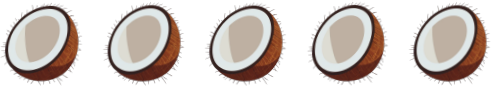

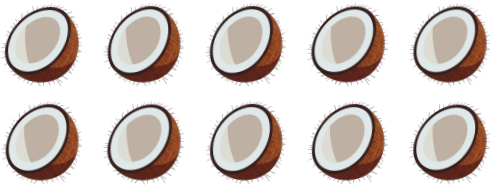