Greater, Less, or Equal?

Name: _____ Date: _____

Compare the two groups. Circle the right symbol.

1

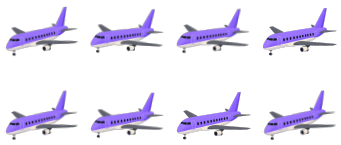

> = <

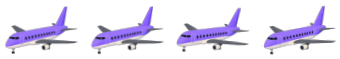

2

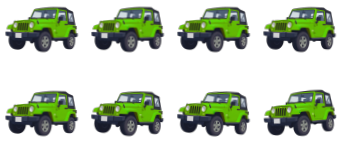

> = <

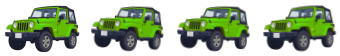

3

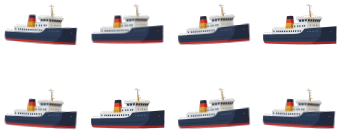

= < >

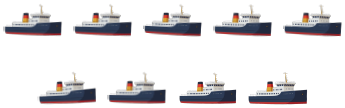

4

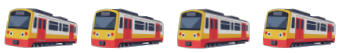

< = >

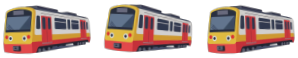