How Many Altogether?

Name: _____ Date: _____

Count both groups together. Write how many in all.

1

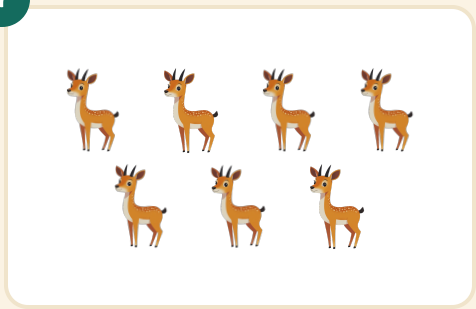

+

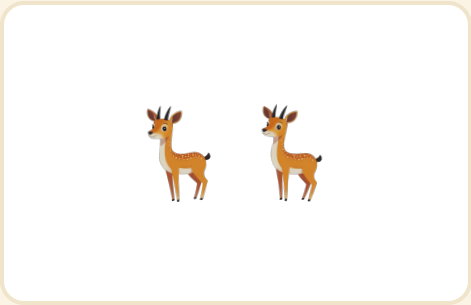

= ☐

2

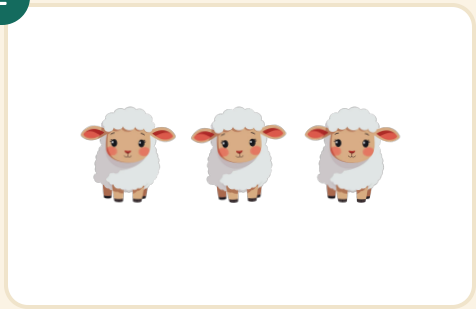

+

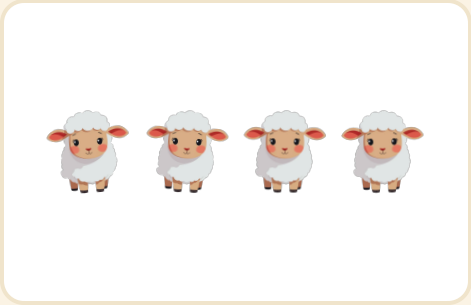

= ☐

3

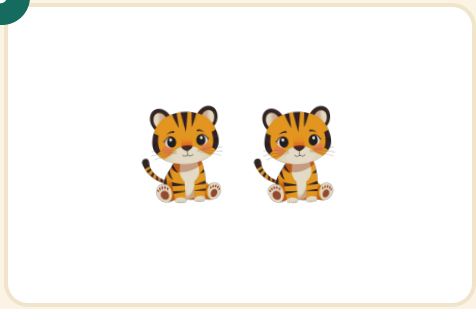

+

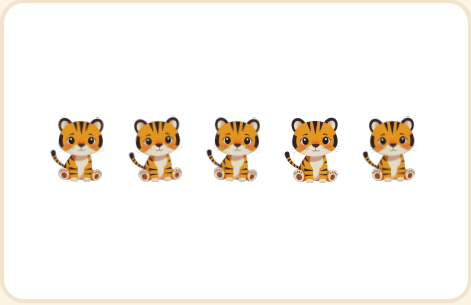

= ☐

4

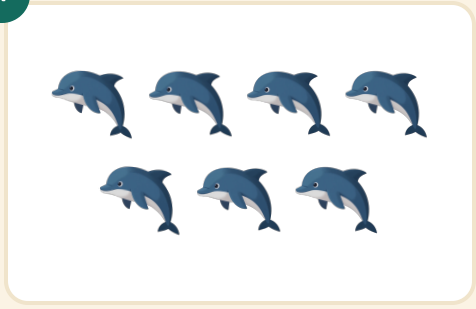

+

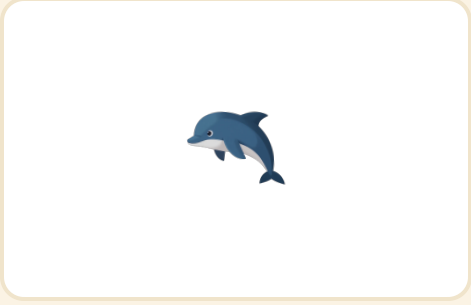

= ☐