Count and Circle

Name: _____ Date: _____

Count the pictures in each box. Circle the right number.

1

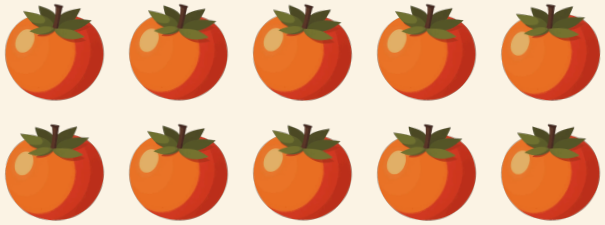

10 7 8

2

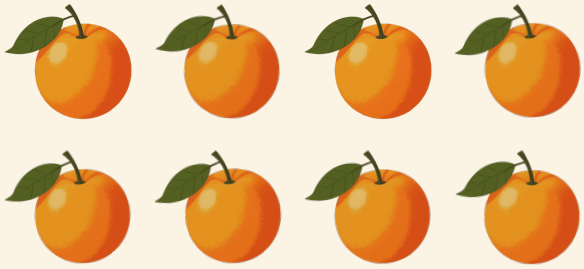

8 10 9

3

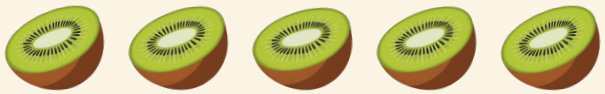

5 6 2

4

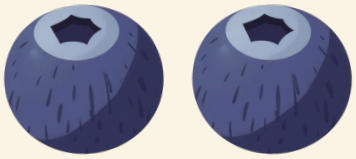

3 5 2

5

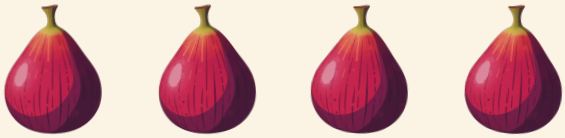

6 2 4

6

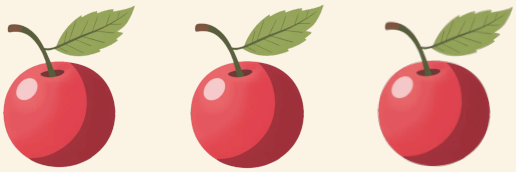

5 3 4