# Thirds and Quarters

Name: _____ Date: _____

Color the fraction of each shape.

**1**

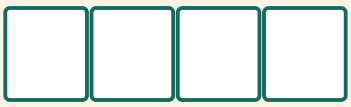

$\frac{3}{4}$ →

**2**

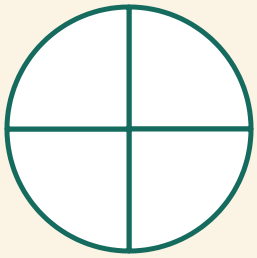

$\frac{2}{4}$ →

**3**

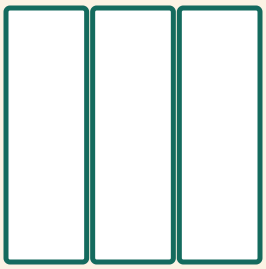

$\frac{1}{3}$ →

**4**

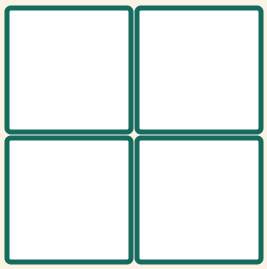

$\frac{1}{4}$ →