Shade the Fraction

Name: _____ Date: _____

Color the right number of parts to show each fraction.

1

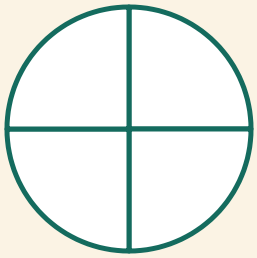

$\frac{2}{4}$ →

2

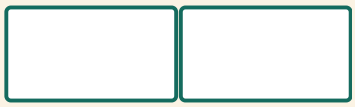

$\frac{1}{2}$ →

3

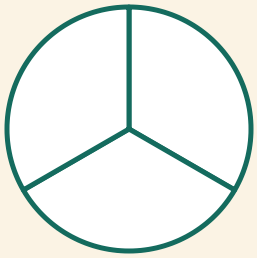

$\frac{1}{3}$ →

4

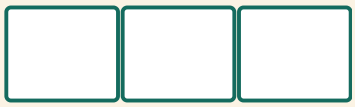

$\frac{2}{3}$ →