Find the Whole

Name: _____ Date: _____

The small bar is one part. Circle the bar that shows the WHOLE.

1

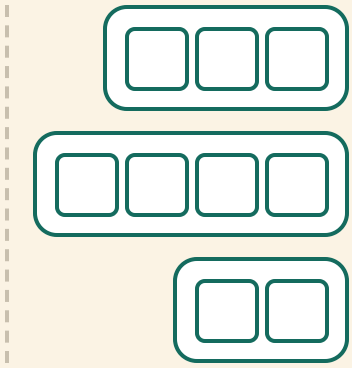

$\frac{1}{3}$

2

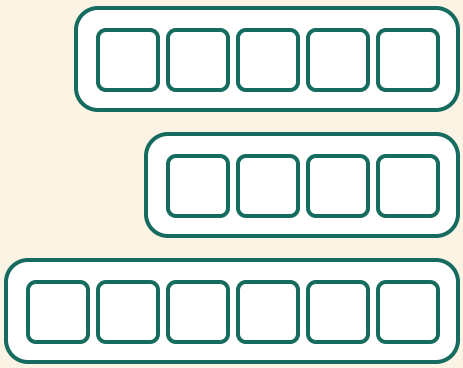

$\frac{1}{5}$

3

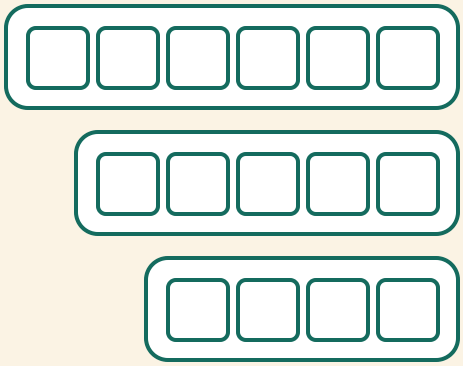

$\frac{1}{5}$