Shade the Fraction

Name: _____ Date: _____

Color the right number of parts to show each fraction.

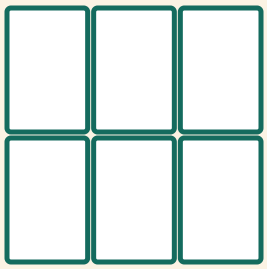

1

$\frac{1}{6}$ →

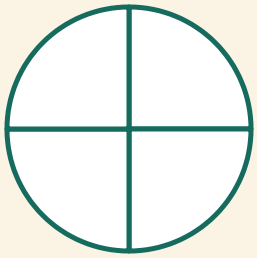

2

$\frac{3}{4}$ →

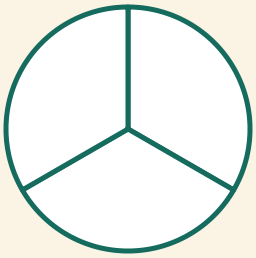

3

$\frac{1}{3}$ →

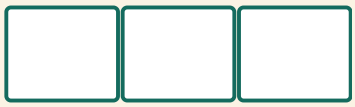

4

$\frac{2}{3}$ →