Name That Fraction

Name: _____ Date: _____

Write the fraction the shaded parts show.

1

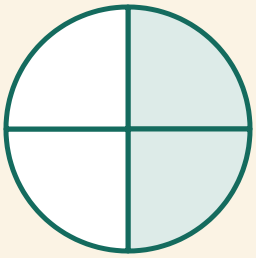

2

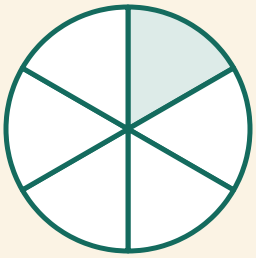

3

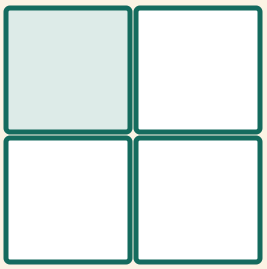

4

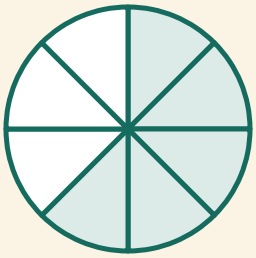